Gentle GUITAR™

Music Math

Add up the value of the notes in each bar. Write your number on the line. Circle T for "true" if the value ads up to 4 counts and F for "false" if it doesn't.

1

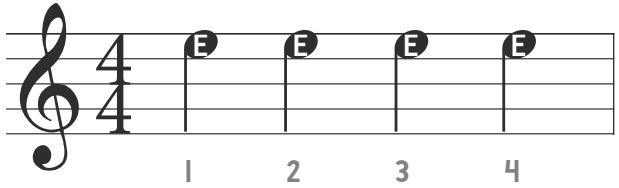

_____ T F

2

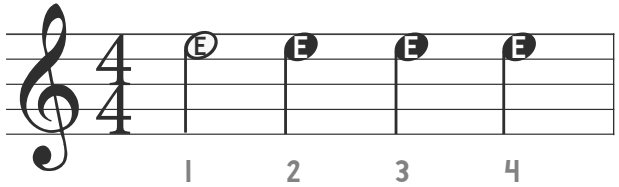

_____ T F

3

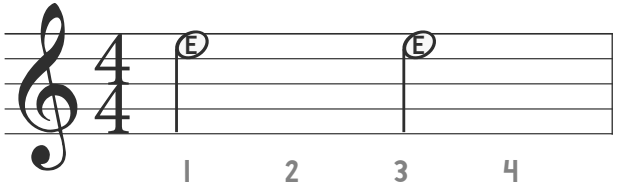

_____ T F

4

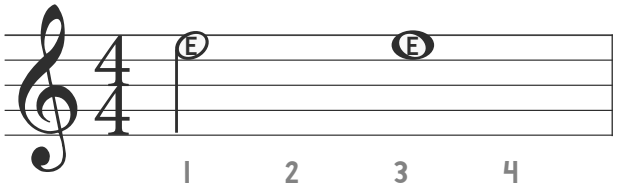

_____ T F

5

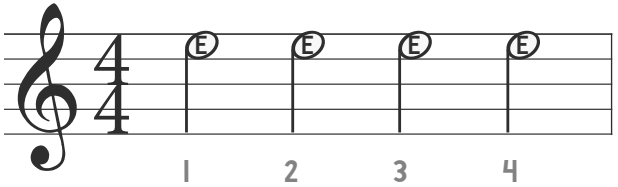

_____ T F

6

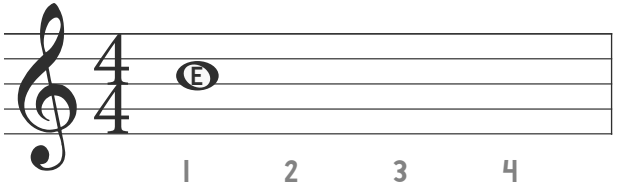

_____ T F

Your Score: ..... /6

How many did you get right?

 Copyright ©2019 Gentle Guitar™ & Inga Hope. All rights reserved. May be printed for individual use with students. Not for resale.